Police Officer
Entry Level Examination
Study Guide

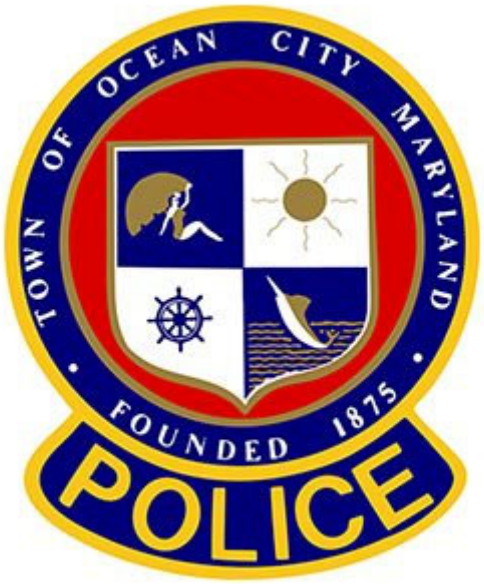

As a matter of convenience, this study guide is provided at no cost to testing candidates and may be reproduced expressly for the sole use by the City of Ocean City and potential test takers for this examination.

Copyright © 2023 Ure Consulting Group, LLC

OVERVIEW

One of the first steps toward becoming a Police Officer for the City of Ocean City is taking and passing a written examination. This examination study guide was written specifically to assist you with test preparation, with understanding the different components of the written examination, as well as providing helpful hints on test taking, and lastly, to provide you with sample exam questions.

The Entrance Exam for Police Officer measures the basic skills necessary to perform successfully as a Police Officer. The test covers four areas: (1) math skills, (2) reading comprehension skills, (3) spelling, (4) vocabulary skills, (5) mechanical aptitude, (6) the ability to understand and rationalize logical sequences, (7) reading retention.

Upon arrival to take the written test, applicants will need to allot up to an hour and a half (1.5 hrs.) of time for the examination. Dress appropriately and comfortably; business attire is not required. You may want to dress in layers in the event the test room is too warm or too cold.

It is important to follow oral and written instructions that are given to you prior to and during the examination. Failure to follow test day instructions can be detrimental to your final score and you could be disqualified for failure to follow instructions. It is therefore, important to ask the examination administrator for assistance if you do not understand any of the instructions. It is each test taker's responsibility to manage their time.

Scratch paper is not provided; however, you are encouraged to use the examination booklet as your "scratch paper" and write directly in it if it is helpful. Examinees will not be allowed to utilize items of assistance, including, but not limited to, cell phones, PDA's, calculators, documents, dictionaries, or any other aid.

EXAM TIME LIMIT

The examination is designed to provide a maximum of an hour and a half (1.5 hrs.) to take the exam. It is in the exam taker's best interest to answer all the questions. If you do not know the answer to a question, you should consider skipping it and return to that question later. As the exam time concludes, be sure you have answered all the questions. If you have some extra time at the end of the exam, you should review your answers and be sure to answer any questions you skipped.

It is an advantage to answer all the exam questions. If you are not sure which answer is correct, eliminate choices you feel certain are wrong. If you can narrow the number of possible correct choices, you increase your chances of answering the question correctly.

HONOR/INTEGRITY

Cheating on exams will not be tolerated. No exceptions. Applicants will be asked to leave the room immediately or disqualified at a later date.

GENERAL POLICIES

- The testing room will close promptly at the start of the examination.
- Photo identification is required for testing.
- Snacks or drinks are prohibited in the testing area.
- No late arrivals. The testing room is closed when the examination begins.
- Cell phones and other electronics are not allowed in the examination room. Please secure them prior to entering the test site.
- Test materials are to remain within the examination room.
- Books, notes and any other test aids not approved by the examination administrator shall be removed from the room.
- Appropriate testing accommodations are available for those with documentation of special needs. If special accommodation is required, contact the City of Ocean City Human Resources Department as soon as possible.
- Individuals may not be accompanied by anyone while testing.
- Exam takers are responsible for adherence to test instructions.
- Coats, hats, purses, book bags and other personal belongings are discouraged to in the testing room.

TIPS ON TESTING ANXIETY

Try to eat healthy meals and snacks. Avoid junk food. A good night's rest the night before is essential and an appropriate meal before the exam will help with hunger pains and noisy stomachs.

Familiarize yourself with the examination site location and where the parking is. Internet maps (Google, Yahoo, MapQuest, etc.) provide a great source to pinpoint the exam site.

Most importantly, do not be late for the examination. Even if you are not a typical "early arrival person," strive to be early (at least one-half hour) the day of the examination. The extra downtime before the exam may help settle testing anxiety.

DAY OF THE EXAM

Arrive at least thirty minutes early on the day of the exam. Applicants who are late will be denied permission to take the exam. It is critical to bring photo identification such as a driver's license or other official picture identification. If you fail to bring official government identification, you will not be permitted to test. Comfortable, casual attire is recommended as the written exam is designed to take up to an hour and a half (1.5 hrs.). The City of Ocean City will provide all necessary supplies, such as pencil with eraser. You are again reminded that you are not allowed to bring in any paper, books, notes, cell phones, PDA's, other any other items of assistance.

WHAT IS ON THE EXAM

The exam consists of (75) questions covering the following subject areas:

- Reading Comprehension
- Mathematics
- Logical Sequence
- Spelling
- Vocabulary
- Mechanical Aptitude
- Reading Retention/Memory

HOW THE EXAM IS SCORED (Scantron)

The exam is 75 multiple choice questions, with four (A, B, C, or D) possible answer choices. The exam is graded on the number of correct answers. You should not leave any answers blank. Any unanswered question is automatically counted as wrong.

The examination booklet may be used as "scratch paper" and may be used to mark on; however, all answers must be indicated on the provided Scantron form. Using a #2 pencil, completely bubble in your answer selection, A, B, C, or D on the provided Scantron answer sheet (as in the example below):

PLEASE NOTE
• Use only a no. 2 pencil.
• Example: (A) ● (C) (D)
• Erase changes COMPLETELY.

(Example)

A good tip is to erase as few times as possible; however, if it is necessary to change your answer, erase carefully and completely. There should only be one answer bubbled in on the Scantron sheet for each question.

As previously stated, if you do not know the answer to a question, you should consider skipping it and return to that question later. As the exam time concludes, be sure you have answered all of the questions. It is better to guess an answer than to leave it blank. If you have some extra time at the end of the exam, you should review your answers and be sure to answer any questions you skipped.

Each correct response will receive one point. The highest possible raw score is 100. Applicants must make a minimum of 70% to successfully pass the examination.

Math Skills

In the math portion of the exam, examinees are provided with situations that require the use of basic arithmetic. Examinees will be required to read a word problem, apply the appropriate arithmetic operations, and then select the correct multiple-choice answer.

Sample questions

1. Following the arrest of three drug dealers, police officers took cash from the arrested persons in the following bill amounts:

	100's	50's	20's
Johnson	20	2	10
Reed	50		
Thompson	10	10	50

How much cash did the officers retrieve from suspect Johnson?

_____ A. $2,300
_____ B. $2,500
_____ C. $5,000
_____ D. $9,800

2. Bail for Mr. Anderson was set at $25,000. In order to be released, he must pay 10% of this in cash. How much must Mr. Anderson pay?

_____ A. $25
_____ B. $250
_____ C. $2,050
_____ D. $2,500

3. A car skidded 8 feet, 11 inches before coming to a complete stop. The accident report must list the distance in inches only. What distance should be entered on the report?

_____ A. 12
_____ B. 88
_____ C. 107
_____ D. 132

4. An appliance store is burglarized and 21 clock radios with a total value of $1050 are stolen. What is the average value of the radios?

_____ A. $21,575
_____ B. $50.00
_____ C. $105.50
_____ D. $22,050

Math Skills (continued)

5. On Thursday, Officer Faber worked the 3 p.m. to 11 p.m. shift. At 10:55 p.m. he was called to the scene of an accident where he remained until 1:30 a.m. How long past his regular shift did Officer Faber work?

_____ A. 2 hours 30 minutes
_____ B. 1 hour 10 minutes
_____ C. 2 hours 15 minutes
_____ D. 3 hours 25 minutes

6. The police officer is called to an accident scene across town from her present location. If she has to travel three miles on Navarro Road, thirteen miles on Route 66, and 14 miles on Interstate 45, assuming that she is traveling 60 mph, how long will it take to arrive at the accident scene?

_____ A. 15 minutes
_____ B. 1 hour
_____ C. 20 minutes
_____ D. 30 minutes

7. $8\frac{1}{3} - 5\frac{5}{6} = X$. Which of the following equals X?

____ A. $2\frac{1}{2}$

____ B. $4\frac{1}{4}$

____ C. $4\frac{1}{6}$

____ D. $2\frac{1}{3}$

8. $5 \times \frac{1}{2} \times \frac{5}{7} = X$. Which of the following equals X?

____ A. $3\frac{2}{7}$

____ B. $2\frac{1}{4}$

____ C. $1\frac{11}{14}$

____ D. $5\frac{3}{7}$

9. Calculate the following equation: Eight vehicles set out to drive to a destination that is 50 miles away. Only seven vehicles completed the trip and the eighth vehicle only completed 50% of the journey. What are the total miles that all eight vehicles drove?

____ A. 375
____ B. 225
____ C. 900
____ D. 450

Reading Comprehension Skills

In the reading comprehension portion of the exam, examinees will read passages relating to police duty and will then answer questions based on these passages. No prior knowledge of law or law enforcement will be needed to answer the questions. All the information needed to answer the questions will be provided in the passage. The passages in the exam are not intended to represent actual law. The passages present potential rules and laws relating to policework.

Sample questions

Read the sample passage below and then answer the sample questions. An example of each type of question is provided.

Questions 1-3 are based on the following passage:

Every inmate entering the jail must be considered a potential carrier of disease and contraband. In order to protect visitors, employees and inmates of the jail, a thorough search of each inmate must be conducted. This search should be performed after booking but before the person has had an opportunity to enter the cell area.

1. According to the sample passage, which of the following is the search specifically designed to protect?

   ____ A. Inmates
   ____ B. Visitors
   ____ C. Employees
   ____ D. All of the above are correct.

2. According to the sample passage, who of the following is a potential carrier of disease and contraband?

   ____ A. Inmates entering the jail
   ____ B. Visitors
   ____ C. Employees
   ____ D. All of the above are correct.

3. According to the passage, a search should be conducted:

   ____ A. Immediately after the person has entered the cell area.
   ____ B. After an inmate enters the holding cell.
   ____ C. After an inmate has been booked.
   ____ D. Immediately, upon an inmate's arrival to the jail.

Reading Comprehension Skills (continued)

Questions 4-6 are based on the following passage:

Steve Lombardi, owner of Handyman Supplies at 1510 N. Nancy Bell Road, Houston, Texas called 911 at 1600 hours, Friday, July 1 to report that his store had been burglarized that evening. Officers Taylor Brown and Mike Grayson arrived at the store at 1610 hours to investigate the incident. Officer Grayson and Officer Brown noticed a green Chevrolet Malibu driving slowly from the area as they arrived, a yellow Ford truck parked out front of the business, and a red Oldsmobile Delta 88 in the driveway across the street. Mr. Lombardi reported that four high end drills, five hammers, and $198.64 from the cash register were missing. Mr. Lombardi found three impact wrenches, eight boxes of nails, and five toolboxes that were just inside the back door that the thieves apparently did not have time to come back and get.

4. Which of the following vehicles were the suspects positively identified to be in?

   ____ A. Yellow Ford truck
   ____ B. Red Oldsmobile Delta 88
   ____ C. Green Chevrolet Malibu
   ____ D. None of the above are correct.

5. The incident was reported to police on which of the following dates:

   ____ A. Thursday, July 15
   ____ B. Friday, July 1
   ____ C. Friday, July 21
   ____ D. Wednesday, July 11

6. How many total tools were stolen from the store?

   ____ A. Three
   ____ B. $198.64
   ____ C. Nine
   ____ D. Sixteen

Reading Retention/Memory

In the reading retention portion of the exam, examinees are required to read a passage in which they will have up to five minutes to review. Notetaking on provided paper is permitted during this time. At the conclusion of the five-minute review and reading period, this document will be taken up and the 75-question (1 ½ hour) examination will be distributed to test candidates.

Language Skills (Vocabulary & Spelling)

In the language skills portion of the exam, examinees are required to identify errors in grammar, punctuation, or spelling. There are two types of questions presented in this section. The first type presents incomplete sentences and the examinee must choose the alternative that best completes the sentence. The second type presents sentences that contain a spelling error and the examinee must choose the alternative that contains the misspelled word.

Sample questions

1. In the past year, the police department handled thousands of 911 calls. During that time, Officer Ryan_____over 1,800 calls.

   ____ A. received
   ____ B. recieved
   ____ C. receved
   ____ D. recievd

2. During an 8-hour shift, Dispatcher Jones's stats indicated that she made five personal phone _____.

   ____ A. call's
   ____ B. calls
   ____ C. calls'
   ____ D. None of the above are correct.

3. All police officers really must have high regard for their own personal appearance because police officers are public figures and are being observed by a perponderance of people on their beat. Which word in the above sentence is misspelled?

   ____ A. perponderance
   ____ B. observed
   ____ C. because
   ____ D. appearance

4. Officer Mike Berman and his partner Officer Steve Bush searched the suspect and found eight in the suspect's back pocket.

   ____ A. knifes
   ____ B. knives
   ____ C. knife
   ____ D. knive's

5. During_____time on the road, police patrol unit #20984 was an excellent running vehicle and in fact, lasted for over 113,498 miles.

   ____ A. its
   ____ B. it's
   ____ C. it'es
   ____ D. it

Logical Sequence (Logical Reasoning) Skills

In the logical sequence skills portion of the exam, examinees will be provided with different series of letters, words, symbols, events, etc. This section tests examinee's ability to think logically and analytically. Examinees are required to assemble the data in a logical or meaningful order.

Sample questions

1. Arrange the following words in a meaningful order:

   1. Death 2. Marriage 3. Education 4. Birth 5. Funeral

   ____ A. 5,1,2,3,4
   ____ B. 4,2,3,1,5
   ____ C. 4,3,2,5,1
   ____ D. 4,3,2,1,5

2. Arrange the following words in a meaningful order:

   1. House 2. Street 3. Room 4. County 5. City

   ____ A. 3,2,1,4,5
   ____ B. 3,1,4,2,5
   ____ C. 3,1,2,4,5
   ____ D. 3,1,2,5,4

3. What number should come next?

   42, 40, 36, 30, 22, _

   ____ A. 8
   ____ B. 16
   ____ C. 10
   ____ D. 12

4. What is the missing letter in this series?

   Q P ___ N M

   ____ A. Q
   ____ B. O
   ____ C. R
   ____ D. S

Mechanical Aptitude Questions

In the mechanical aptitude skills portion of the exam, examinees will be provided with different series of diagrams. Mechanical aptitude tests is a broad term for assessment tests evaluating mechanical understanding and mechanical knowledge.

Sample questions

1.

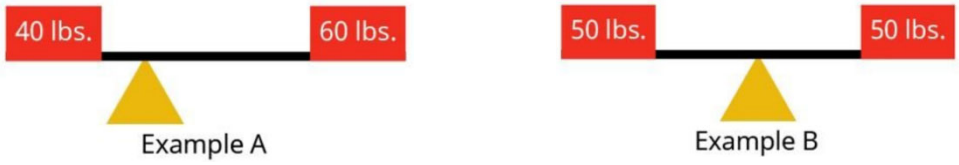

Looking at the two examples in the diagram shown below, which of the two is physically possible?

_____ A. Only Example A is physically possible.
_____ B. Only Example B is physically possible.
_____ C. Both examples are physically possible.
_____ D. Neither example are physically possible.

2.

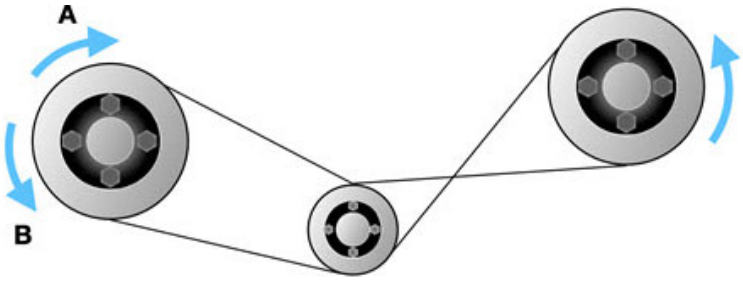

Based off the pulley on the right side, which direction will the pulley on the left side rotate?

_____ A. Direction A
_____ B. Direction B
_____ C. Both Direction A and B
_____ D. None of the above are correct.

Entrance Exam Study Guide Answer Key

Math Skills

#1 A
#2 D
#3 C
#4 B
#5 A
#6 D
#7 A
#8 C
#9 A

Reading Comprehension Skills

#1 D
#2 A
#3 C
#4 D
#5 B
#6 C

Language Skills

#1 A
#2 B
#3 A
#4 B
#5 A

Logical Sequence (Logical Reasoning) Skills

#1 D (First of all, a person is born (birth), then takes an education, after is married, then dies (death), and then a funeral.)
#2 D (Someone lives in a room, in a house, on a street, in a city, in a county)
#3 D (42-**2**=40; 40-**4**=36, 36-**6**=30, 30-**8**=22, 22-**10**=12)
#4 B (Reverse order of alphabet. M-N-O-P-Q in reverse)

Mechanical Aptitude

#1 A Only Example B is physically possible since the boxes are weighted equally, and the base balances the two by being placed in the middle. Example A is physically impossible because the two boxes are not weighted equally, and the base is not set in the middle.

#2 A The pulley on the far right is turning counter clockwise (left to right), which causes the pulley on the left to turn clockwise (right to left), or answer A.